Grade 3
Math Practice Booklet

April - June

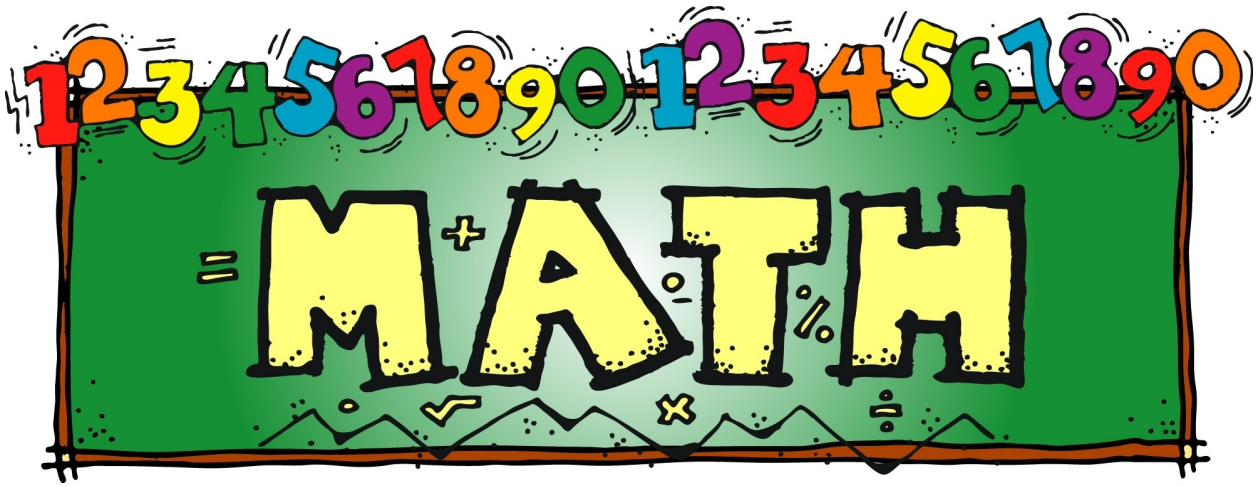

Name: _____

Booklet 2 - Week 1

Day 1 Quick Check 9 - 5 =. 8 - 6 = 7 - 4 =. 8 - 3 = 6 - 6 =. 9 - 7 = 13 - 2 =. 11 - 4 =	If there are a total of 16 legs then how many birds are there? _____	Subtract 579 - 427	Fill in the blank: 15 - _____ = 6	What is half of 18? _____	What is the value of the digit 7 in the number 375? _____
Day 2 Quick Check 8 - 4 =. 8 - 7 = 5 - 3 =. 9 - 4 = 8 - 6 =. 9 - 3 = 12 - 4 =. 15 - 2 =	Double 8 and then subtract 3. What do you get? _____	I am 23 less than 67. What number am I? _____	Write these numbers in decreasing order: 456 54 654 645 65 _____		9 hundreds + 0 tens + 4 ones _____
Day 3 Quick Check 9 - 2 =. 9 - 8 = 6 - 4 =. 7 - 5 = 9 - 7 =. 9 - 5 = 14 - 4 =. 13 - 3 =	Subtract 962 - 417	Mom bakes 12 cookies on Sunday. You are allowed to eat 2 cookies each day. On what day will you eat the last cookie? _____		Put the following numeral in expanded form: 579 _____ _____	What is 16 shared equally among 4? _____
Day 4 Quick Check 10 - 5 =. 6 - 3 = 7 - 7 =. 8 - 2 = 8 - 5 =. 10 - 7 = 9 - 9 =. 10 - 4 =	What number is 2 more than 639? _____	Use <, >, or = to make the statement correct: 731 713	4 more students were asked what their favourite activity is. 2 said Jumping Rope, 1 said Roller Skating, and 1 said Bicycling. Add that information to the graph.	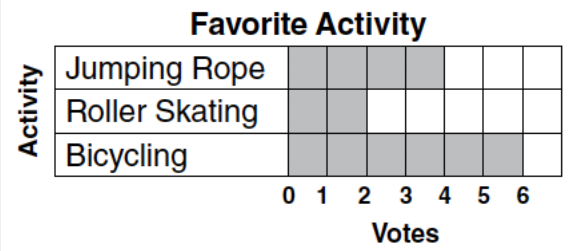	

Booklet 2 – Week 2

Day 1

Quick Check

1 x 3 =	5 x 1 =
4 x 2 =	3 x 1 =
5 x 0 =	2 x 4 =
3 x 2 =	5 x 2 =

If there are a total of 12 legs then how many dogs are there?

_____

Add

$$\begin{array}{r} 234 \\ +\ \underline{195} \end{array}$$

Fill in the blank:

12 + _____ = 18

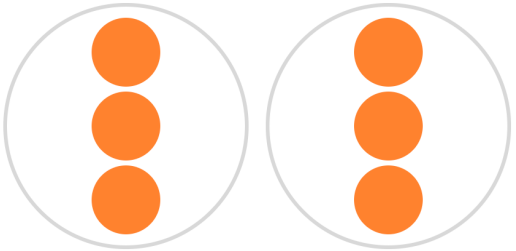

6 circles are divided into 2 groups.

How many circles are in each group? _____

Complete the division sentence below:

6 ÷ 2 = _____

Day 2

Quick Check

2 x 3 =	3 x 1 =
1 x 2 =	4 x 2 =
0 x 3 =	5 x 3 =
3 x 4 =	2 x 2 =

Double 5 and then add 2. What do you get?

_____

I am 10 less than 81. What number am I?

_____

Today is Tuesday. Two days from now it will be _____.

Day 3

Quick Check

1 x 5 =	3 x 1 =
4 x 3 =	3 x 2 =
3 x 0 =	2 x 5 =
0 x 2 =	4 x 2 =

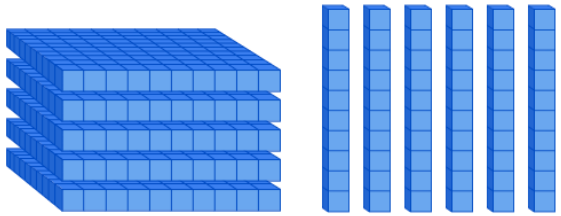

What number is shown by the base-ten blocks below? _____

How many dimes are in $2.00?

_____

Put the following numeral in written form:

602

_____

_____

You have 4 plates. There are 2 cookies on each plate. How many cookies do you have?

_____

Day 4

Quick Check

1 x 1 =	5 x 2 =
4 x 4 =	3 x 2 =
1 x 0 =	2 x 1 =
2 x 2 =	4 x 3 =

List the foods in the chart from <u>least favourite</u> to <u>most favourite</u>.

Favorite Foods

Spaghetti	5
Tacos	3
Pizza	8
Macaroni and Cheese	4

Booklet 2 – Week 3

Day 1

Quick Check

1 x 4 =. 5 x 2 =
3 x 2 =. 4 x 1 =
4 x 0 =. 2 x 3 =
1 x 2 =. 5 x 4 =

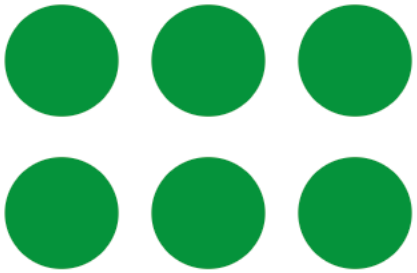

Write the multiplication sentence that is shown by the following array:

_____ x _____ = _____

Fill in the blank:

30 – _____ = 24

What is half of 14?

_____

What is the value of the digit 5 in the number 528?

_____

Day 2

Quick Check

2 x 0 =. 3 x 2 =
1 x 3 =. 1 x 2 =
0 x 5 =. 5 x 2 =
3 x 3 =. 4 x 2 =

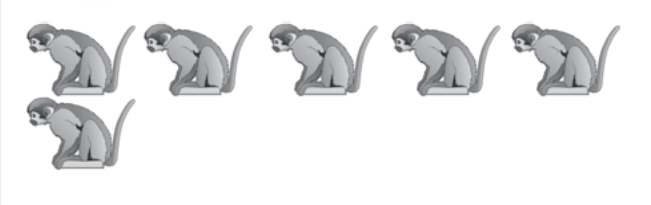

Circle half of the monkeys.

How many quarters are in $2.00?

_____

Day 3

Quick Check

1 x 3 =. 3 x 4 =
4 x 4 =. 5 x 2 =
3 x 2 =. 3 x 5 =
0 x 4 =. 4 x 3 =

Subtract

$$\begin{array}{r} 436 \\ -\ 97 \\ \hline \end{array}$$

Write these numbers in increasing order:

321 23 213 312 132

_____

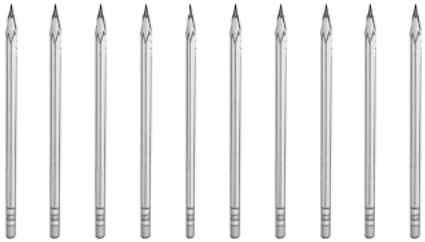

Circle the pencil that is fifth from the left.

Day 4

Quick Check

1 x 1 =. 0 x 0 =
5 x 5 =. 4 x 4 =
4 x 0 =. 3 x 3 =
3 x 3 =. 2 x 2 =

What number is 5 more than 36?

_____

Use <, >, or = to make the statement correct:

509 590

How many people in all answered the survey about their favourite food?

_____

Favorite Foods

Spaghetti	5
Tacos	3
Pizza	8
Macaroni and Cheese	4

Booklet 2 - Week 4

Day 1

Quick Check

1 x 3 =. 5 x 1 =
4 x 2 =. 3 x 1 =
5 x 0 =. 2 x 4 =
3 x 2 =. 5 x 2 =

There are 6 crayons in a box. I have 2 boxes of crayons. How many crayons do I have?

_____

Add

530
+ 299

Fill in the blank:

_____ - 2 = 8

What is half of 24?

_____

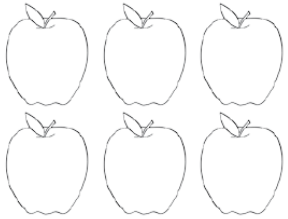

Colour in half of the apples.

Day 2

Quick Check

2 x 3 =. 3 x 1 =
1 x 2 =. 4 x 2 =
0 x 3 =. 5 x 3 =
3 x 4 =. 2 x 2 =

Double 10 and then subtract 4. What do you get?

_____

What is the next even number after 74?

_____

What month comes after January?

_____

Draw an array to show 2 x 5.

Day 3

Quick Check

1 x 5 =. 3 x 1 =
4 x 3 =. 3 x 2 =
3 x 0 =. 2 x 5 =
0 x 2 =. 4 x 2 =

Subtract

612
- 135

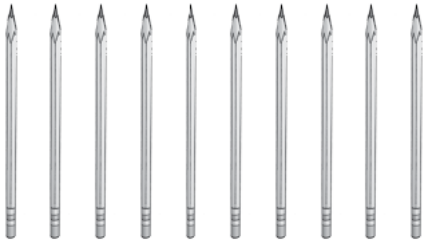

Can the following group of pencils be broken up in equal groups of 3? Why or why not?

_____

_____

Use the chart below to answer the following questions:

1. How many MORE people chose red as their favourite colour compared to yellow?

   _____

2. How many people people chose green or blue?

   _____

Day 4

Quick Check

1 x 1 =. 5 x 2 =
4 x 4 =. 3 x 2 =
1 x 0 =. 2 x 1 =
2 x 2 =. 4 x 3 =

What is the next odd number after 99?

_____

Favorite Color

Red	13
Blue	10
Yellow	9
Green	10

Booklet 2 – Week 5

Day 1

Quick Check

1 x 3 =	5 x 1 =
4 x 2 =	3 x 1 =
5 x 0 =	2 x 4 =
3 x 2 =	5 x 2 =

If there are a total of 22 legs then how many birds are there?

_____

Subtract

522
- 422

Fill in the blank:

15 + _____ = 25

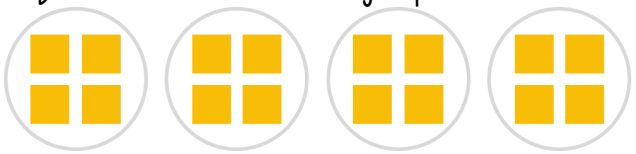

16 squares are divided into 4 groups.

How many circles are in each group? _____

Complete the division sentence below:

_____ ÷ 4 = _____

Day 2

Quick Check

2 x 3 =	3 x 1 =
1 x 2 =	4 x 2 =
0 x 3 =	5 x 3 =
3 x 4 =	2 x 2 =

Double 5 and then subtract 2. What do you get?

_____

I am 10 less than 82. What number am I?

_____

Write the number:

4 hundreds, 6 tens, 2 ones

_____

Day 3

Quick Check

1 x 5 =	3 x 1 =
4 x 3 =	3 x 2 =
3 x 0 =	2 x 5 =
0 x 2 =	4 x 2 =

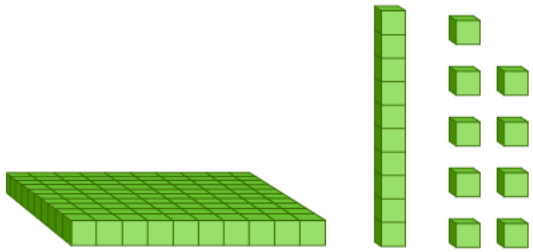

What number is shown by the base-ten blocks below? _____

Add

238
+ 623

Put the following numeral in expanded form:
629

_____

_____

What is 20 shared equally among 5?

_____

Day 4

Quick Check

1 x 1 =	5 x 2 =
4 x 4 =	3 x 2 =
1 x 0 =	2 x 1 =
2 x 2 =	4 x 3 =

How many students choose red or green as their favourite colour? _____

How many more students choose red as their favourite colour over yellow? _____

Favorite Color

Red	13
Blue	10
Yellow	9
Green	10

Booklet 2 – Week 6

Day 1

Quick Check

1 x 4 =. 5 x 2 =
3 x 2 =. 4 x 1 =
4 x 0 =. 2 x 3 =
1 x 2 =. 5 x 4 =

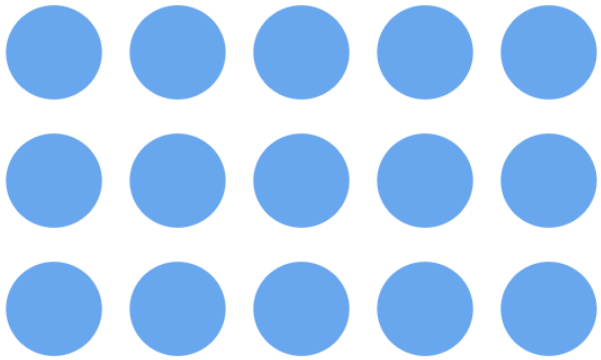

Write the multiplication sentence that is shown by the following array:

_____ x _____ = _____

Fill in the blank with the correct operation.

15 ___ 7 = 22

What is the next odd number that comes after 69?

_____

What month comes before November?

_____

Day 2

Quick Check

2 x 0 =. 3 x 2 =
1 x 3 =. 1 x 2 =
0 x 5 =. 5 x 2 =
3 x 3 =. 4 x 2 =

6 + 6 + 6 + 6 is equal to:

(this is a multiple choice question – select one answer)

a. 4 + 6
b. 6 x 4
c. 6 x 6 x 6 x 6
d. 6 ÷ 4

9 hundreds + 0 tens + 4 ones

_____

Day 3

Quick Check

1 x 3 =. 3 x 4 =
4 x 4 =. 5 x 2 =
3 x 2 =. 3 x 5 =
0 x 4 =. 4 x 3 =

Subtract

640
- 209

There are 14 birds in 2 nests. How many birds are in each nest? (hint: draw 14 birds (X's) into 2 nests (circles) to help you)

_____

Put the following numeral in written form:

611

_____
_____

What is the missing number?

44, 48, _____, 56, 60

Day 4

Quick Check

1 x 1 =. 0 x 0 =
5 x 5 =. 4 x 4 =
4 x 0 =. 3 x 3 =
3 x 3 =. 2 x 2 =

What is the number of fingers on 3 kids?

_____

How many chairs will you have if you have a total of 20 chair legs?

_____

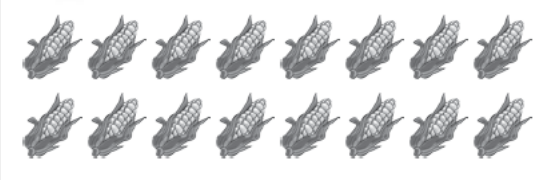

Circle groups of four. Then complete the division sentence under the picture.

_____ ÷ 4 = _____

Booklet 2 – Week 7

Day 1

Quick Check

1 x 3 =.	5 x 1 =
4 x 2 =.	3 x 1 =
5 x 0 =.	2 x 4 =
3 x 2 =.	5 x 2 =

I am an odd number between 59 and 63. What number am I?

_____

Add

579
+ 227

Today is Tuesday, May 4th. What day of the month will be it on Friday?

May _____

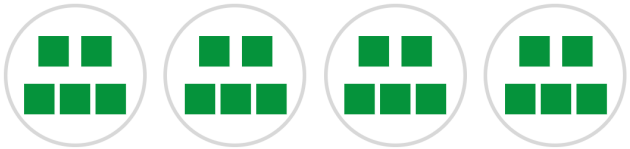

20 squares are divided into 4 groups.

How many circles are in each group? _____

Complete the division sentence below:

_____ ÷ 4 = _____

Day 2

Quick Check

2 x 3 =.	3 x 1 =
1 x 2 =.	4 x 2 =
0 x 3 =.	5 x 3 =
3 x 4 =.	2 x 2 =

Triple 4 and then add 2. What do you get?

_____

What is the value of the digit 3 in the number 371?

_____

Together, Sammy and Trent have 14 cars. Half of the cars are Sammy's. How many cars does Trent have?

_____

Day 3

Quick Check

1 x 5 =.	3 x 1 =
4 x 3 =.	3 x 2 =
3 x 0 =.	2 x 5 =
0 x 2 =.	4 x 2 =

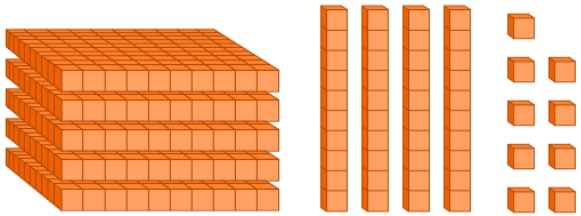

What number is shown by the base-ten blocks below? _____

True or false:
4 x 2 = 2 + 2 + 2 + 2

_____

Fill in the missing number:

85, _____, 105, 115, 125

What number is 100 more than 267?

_____

Day 4

Quick Check

1 x 1 =.	5 x 2 =
4 x 4 =.	3 x 2 =
1 x 0 =.	2 x 1 =
2 x 2 =.	4 x 3 =

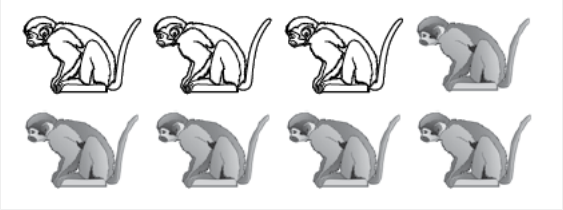

What fraction of the monkeys are shaded?

_____

Booklet 2 - Week 8

Day 1

Quick Check

1 x 4 =. 5 x 2 =
3 x 2 =. 4 x 1 =
4 x 0 =. 2 x 3 =
1 x 2 =. 5 x 4 =

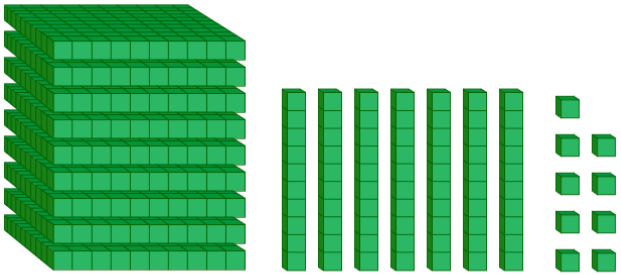

Write the number that is shown by these base-ten blocks

_____

Fill in the blank:

11 + _____ = 19

If you divide me by 2, you get 6. What number am I?

_____

How many days are there in 3 weeks?

_____

Day 2

Quick Check

2 x 0 =. 3 x 2 =
1 x 3 =. 1 x 2 =
0 x 5 =. 5 x 2 =
3 x 3 =. 4 x 2 =

Write these numbers in increasing order:

516 51 615 651 56

_____

What do you get if you add one hundred to 367?

_____

Day 3

Quick Check

1 x 3 =. 3 x 4 =
4 x 4 =. 5 x 2 =
3 x 2 =. 3 x 5 =
0 x 4 =. 4 x 3 =

Add

$$\begin{array}{r} 329 \\ +\ 256 \\ \hline \end{array}$$

If 20 pencils are shared equally among 4 students, how many pencils will each student get? Draw a picture to prove your answer.

_____

It is March. Toby's birthday is in 4 months. In what month is Toby's birthday?

_____

Tina's favourite number is 57. Logan's favourite number is 2 tens and 4 ones less than Tina's. What is Logan's favourite number?

_____

Day 4

Quick Check

1 x 1 =. 0 x 0 =
5 x 5 =. 4 x 4 =
4 x 0 =. 3 x 3 =
3 x 3 =. 2 x 2 =

How many months are in half a year?

_____

Daniel earns 3 stickers per day. How many days will it take him to earn 12 stickers?

_____

How many times did the coin toss come up heads?

_____

How many times did you coin toss come up tails?

_____

Coin Tosses

Heads	𝍸 𝍸 𝍸 𝍸 |||
Tails	𝍸 𝍸 𝍸 𝍸 |

Booklet 2 – Week 9

Day 1

Quick Check

1 x 3 =. 5 x 1 =
4 x 2 =. 3 x 1 =
5 x 0 =. 2 x 4 =
3 x 2 =. 5 x 2 =

If there are a total of 22 legs then how many birds are there?

_____

Subtract

423
- 275

Fill in the blank:

20 - _____ = 12

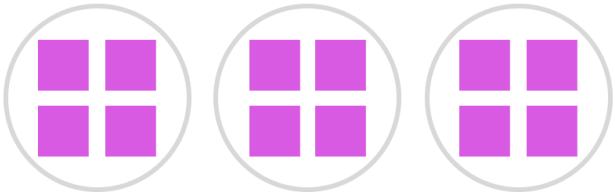

12 squares are divided into 3 groups.

How many circles are in each group? _____

Complete the division sentence below:

_____ ÷ 3 = _____

Day 2

Quick Check

2 x 3 =. 3 x 1 =
1 x 2 =. 4 x 2 =
0 x 3 =. 5 x 3 =
3 x 4 =. 2 x 2 =

Double 4 and then add 2. What do you get?

_____

I am 12 less than 50. What number am I?

_____

4 hundreds + 8 tens + 0 ones

_____

Day 3

Quick Check

1 x 5 =. 3 x 1 =
4 x 3 =. 3 x 2 =
3 x 0 =. 2 x 5 =
0 x 2 =. 4 x 2 =

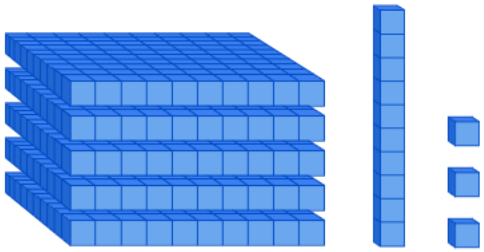

What number is shown by the base-ten blocks below? _____

Use <, >, or = to make the statement correct:

531. 513

Put the following numeral in written form:

211

_____
_____

What is 15 shared equally among 5?

_____

Day 4

Quick Check

1 x 1 =. 5 x 2 =
4 x 4 =. 3 x 2 =
1 x 0 =. 2 x 1 =
2 x 2 =. 4 x 3 =

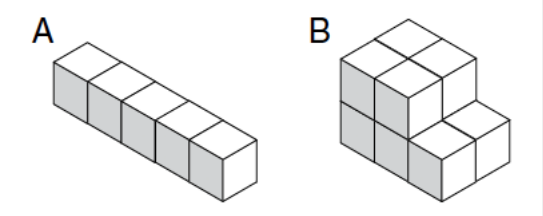

How many cubes would it take to create shape A?

_____

How many cubes would it take to create shape B?

_____

Booklet 2 - Week 10

Day 1

Quick Check

1 x 4 =. 5 x 2 =
3 x 2 =. 4 x 1 =
4 x 0 =. 2 x 3 =
1 x 2 =. 5 x 4 =

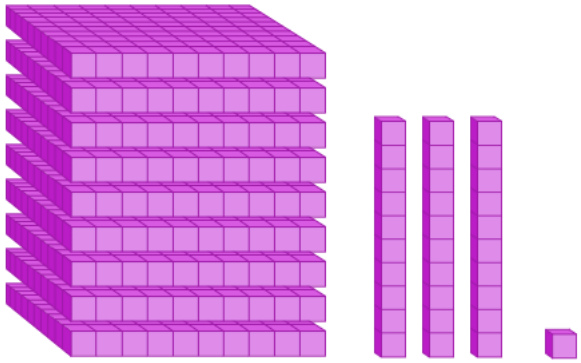

Write the number that is shown by these base-ten blocks

_____

Today is Friday. Three days from now it will be _____.

I am 10 less than 136. What number am I?

_____

What is the value of the digit 4 in the number 408?

_____

Day 2

Quick Check

2 x 0 =. 3 x 2 =
1 x 3 =. 1 x 2 =
0 x 5 =. 5 x 2 =
3 x 3 =. 4 x 2 =

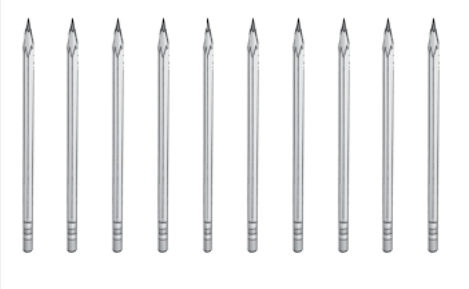

Colour the fourth pencil from the right blue.

Colour the ninth pencil from the left red.

Day 3

Quick Check

1 x 3 =. 3 x 4 =
4 x 4 =. 5 x 2 =
3 x 2 =. 3 x 5 =
0 x 4 =. 4 x 3 =

Subtract

$$\begin{array}{r} 990 \\ -\ 521 \\ \hline \end{array}$$

Mom bakes 10 cookies on Sunday. You are allowed to eat 2 cookies each day. On what day will you eat the last cookie?

_____

Draw an array to show 3 x 4.

What is the next even number after 78?

_____

Day 4

Quick Check

1 x 1 =. 0 x 0 =
5 x 5 =. 4 x 4 =
4 x 0 =. 3 x 3 =
3 x 3 =. 2 x 2 =

What number is 5 more than 543?

_____

Write the number:

7 hundreds, 0 tens, 3 ones

_____

Create a tally chart using these clues:
17 people like reading
5 more people like toys than reading.
6 less people like video games than reading.

Favorite Free-Time Activities

Reading	
Video Games	
Toys	